Department of Mathematics and Statistics
Lake shore campus | 1032 W. Sheridan Road | Chicago, Illinois 60660
Phone 773.508.3558 | Fax 773.508.2123 | www.math.luc.edu

Math 131 - Spring 2024 - Common Final Exam, version A

Print name:_____

Print instructor's name:_____

Directions:

- This exam has 14 questions worth a total of 100 points.
- Fill in your name and instructor's name above.
- Show your work. Answers (even correct ones) without the corresponding work will receive no credit.
- You may use a calculator which cannot connect to the internet. The use of any notes or electronic devices other than a calculator is prohibited.

Good luck!

Question:	1	2	3	4	5	6	7	8
Points:	6	5	13	11	5	6	6	8
Score:								

Question:	9	10	11	12	13	14	Total
Points:	10	8	5	4	5	8	100
Score:							

1. After putting money into an investment fund for *t* months, your balance is *B* dollars, where $B = g(t)$. Give a one-sentence interpretation of each statement below. You must include units in your interpretation.

   a. (2 points) $g(20) = 1345$

      Example answer : "At 20 months, the balance in the fund is $1345."
      1 pt for correct input and output
      1 pt for correct units throughout

   b. (2 points) $g'(20) = -12$

      Example answer: "At 20 months, the account is losing $12 per month."
      1 pt for correct input and output
      1 pt for correct units throughout

   c. (2 points) $\int_0^{20} g'(t)dt = 155$

      Example answer : "Over the first 20 months, the total change in the fund's balance is $155."
      1 pt for correct input and output
      1 pt for correct units throughout

2. (5 points) The revenue (in thousands of dollars) generated by a company's service is found using the function $R(q) = \sqrt{e^q + 3q}$ where *q* is the number of times the service is provided to a client. Using calculus, estimate the additional revenue generated by increasing *q* one unit at $q = 5$. Provide units and round your answer to two decimal places.

   SOLUTION: $\boldsymbol{R'(5) = 5.92 \text{ thousands of } \$\, per\ unit}$
   1 pt for evidence of chain rule
   2 pts for correct R'(q)
   1 pt for correct R'(5)
   1 pt for correct units

3. Let $f(x) = x^3 - 3x^2 + 1$ have domain $(-\infty, \infty)$.

a. (2 points) Find $f'(x)$.

SOLUTION: $\boldsymbol{f'(x) = 3x^2 - 6x}$ (2 pts)

b. (2 points) Find the x-coordinates of all critical points of $f(x)$.

SOLUTIONS: Crit pts at x = 0 and x = 2 (1 pt each)

c. (3 points) Using either the first or second-derivative test, find and classify all critical points of $f(x)$ as a local maximum, local minimum, or neither. <u>You must show your work</u>.

SOLUTIONS: Local min at x = 2, local max at x = 0
1 pt for evidence of either derivative test used.
1 pt for each correct classification.

d. (3 points) Does $f(x)$ have a global maximum? Does $f(x)$ have a global minimum? Explain your answers using a complete sentence for each.

SOLUTIONS: There is neither a global max or min
1 pt for "no" for each question, or "Neither exists".
1 pt each for justifications that use the end behavior or range in the explanation.

e. (3 points) Use calculus to find the x-coordinates of any inflection points. Justify your answer in a complete sentence

SOLUTION: Inflection point at x = 1.
1 pt for setting f''(x) = 0
1 pt for possible inflection point at x = 1
1 pt for a check for concavity change on either side of x = 1

4. The table below gives several values of a continuous, invertible function $f(x)$. Assume that the domain of both $f(x)$ and $f'(x)$ is the interval $(-\infty, \infty)$.

x	0	4	8	12	16	20	24	28	32
$\boldsymbol{f(x)}$	-9	-5	-1	4	5	8.5	11	13.5	16

a. (3 points) Evaluate each of the following. **(1 pt for each correct answer.)**

   i. $f(f(32))$ **= 5**

   ii. $f^{-1}(11)$ **= 24**

   iii. $f^{-1}(f(4)+4)$ **= 8**

b. (2 points) Compute the *average rate of change* of f on the interval $12 \leq x \leq 24$. Show your work.

   SOLUTION: Average rate of change = $\boldsymbol{\frac{7}{12}}$

   1 pt for some difference quotient evaluated

   1 pt for correct dq and solution

c. (2 points) Estimate $f'(20)$. You must show your work.

   SOLUTION: $\boldsymbol{f'(20) \approx \frac{3}{4} = 0.75}$

   1 pt for some difference quotient evaluated

   1 pt for a correct dq average and solution

d. (2 points) Suppose $f'(24) = 0.6$. $Estimate\ f(23)$. Show your work.

   SOLUTION: $\boldsymbol{f(23) \approx 10.4}$

   2 pts for correct use of given f' and answer

e. (2 points) If $f''(24) = -0.3$, do you expect your estimate in (d) to be an *overestimate* or an *underestimate*? Explain.

   SOLUTION: Overestimate

   1 pt for "Overestimate"

   1 pt for correct statement about the fact that f'(x) is decreasing at x=24

5. (5 points) Evaluate the following definite integral <u>exactly</u> using the Fundamental Theorem of Calculus. Show your work. A calculator solution will earn no credit.

$$\int_0^2 (4x + 2e^x)dx$$

SOLUTION: $\mathbf{6 + 2e^2}$
2 pts for correct antiderivative
2 pts for correct use of x = 0 and x = 2 in the FToC
1 pt for exact answer

6. (6 points) Let $\frac{dy}{dt} = 4 + 3\sin(t)$. Find a formula for *y* in terms of *t* with the initial condition *y* = 7 when *t* = 0. Show your work.

SOLUTION: $\boldsymbol{y = 4t - 3\cos(t) + 10}$
2 pts for correct antiderivative
1 pt for including the constant of integration
1 pt for the correct use of t = 0 and y = 7
2 pts for correct equation for y

7.

a.

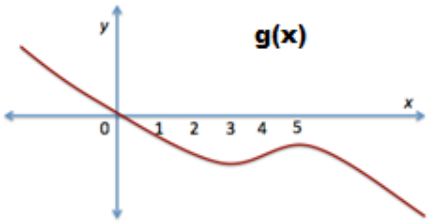

(3 points) The graph of $y = g(x)$ is shown here. Which one of the graphs below it could be the graph of its derivative, $g'(x)$? **Choose one and write the letter in the box below the graphs.**

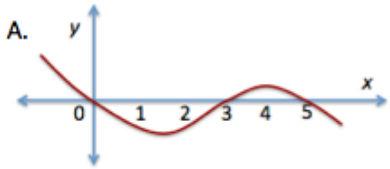

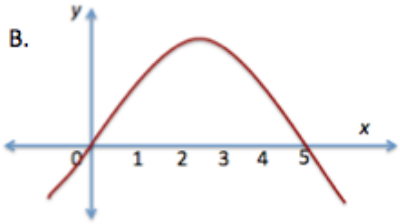

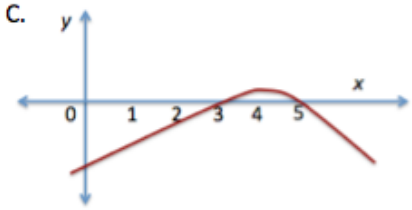

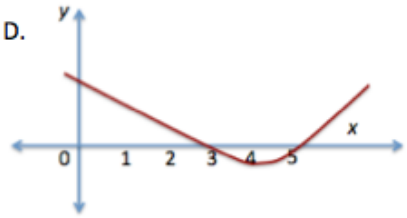

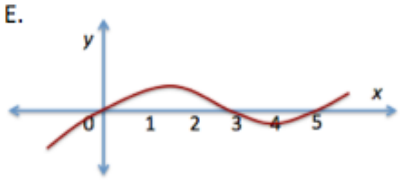

The graph of $g'(x)$ is **C** **(3 pts for correct choice)**

b. (3 points) Provide an explanation for your choice in part (a). State clearly why your choice is the only possible answer.

1 pt for any correct statement relating tangent line slopes to values of g'(x)

1 pt for at least one correct connection between tangent line slopes of g(x) and the chosen answer

1 pt for for a correct statement about the tangent line slopes of g(x) and C on the interval $(-\infty, 3)$

8.

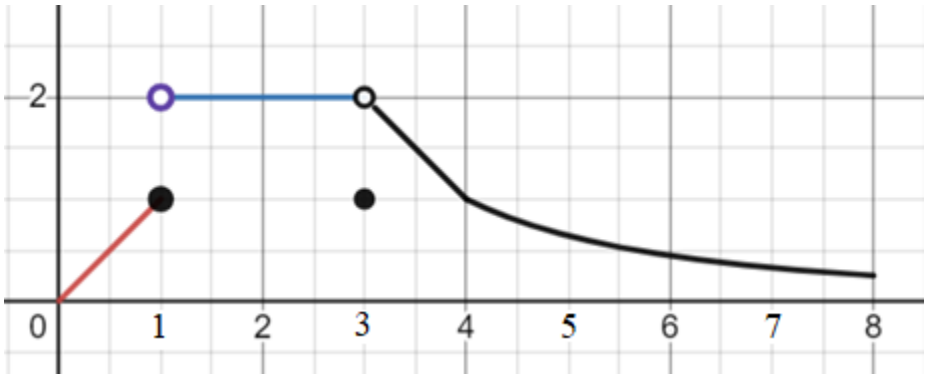

Consider the graph of $y = f(x)$ given below with domain $[0, 8]$.

a. (2 point) At which of the following points does $\lim_{x \to p} f(x)$ exist?

Circle all correct answers or write NONE.

p = 1 p = 2 p = 3 p = 4 p = 5 p = 6 p = 7

2 pts for completely correct answer

b. (2 point) What is the value of $\lim_{x \to 1^-} f(x)$?

Circle all correct answers.

0 1 2 3 DNE

2 pts for selecting only the value 1

c. (2 point) At which of the following points is f continuous?

Circle all correct answers or write NONE.

p = 1 p = 2 p = 3 p = 4 p = 5 p = 6 p = 7

2 pts for completely correct answer

d. (2 points) Find $f'(3.5)$. Show your work.

SOLUTION: $\boldsymbol{f'(3.5) = -1}$

1 pt for attempt at finding the slope of the line at x = 3.5

1 pt for correct value

9.

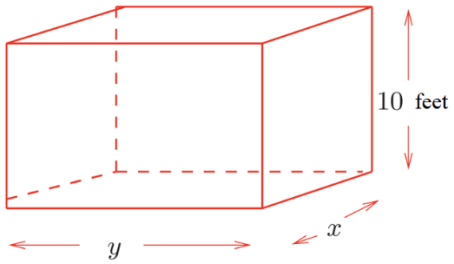

Pandora has decided to build a display tank to house her carnivorous plants. She wants <u>five sides</u> to be made of glass and the <u>top to be open</u>. She also demands that the height be 10 feet.

Let the width be *x* (in feet), length be *y* (in feet), and the volume be *V*.

a. (2points) Express the volume of the box in terms of *x* and *y*.

SOLUTION: $\boldsymbol{V = 10xy}$

1 pt for use of box volume formula

1 pt for correct expression

b. (2 points) Write a formula for the total surface area, *A*, of the glass needed to build this box as a function of *x* and *y*.

SOLUTION: $\boldsymbol{A = 20x + 20y + xy}$

1 pt for any summation of the rectangular side areas

1 pt for correct expression

c. (3 points) Pandora decides she wants the total volume to be 1000 cubic feet. Express the surface area, *A*, as a function of a single variable.

SOLUTION: $\boldsymbol{A = 20x + \frac{2000}{x} + 100 \quad or \quad A = 20y + \frac{2000}{y} + 100}$

1 pt for an attempt to set V = 1000 and solve for one variable

1 pt for $\boldsymbol{y = \frac{100}{x} \quad or \quad x = \frac{100}{y}}$

1 pt for correct substitution back into expression for A

d. (3 points) Given that the glass needed is very expensive, using calculus, find *x* and *y* that minimize the surface area needed to make the box. Show all work.

SOLUTIONS: x = 10 feet and y = 10 feet

1 pt for correct derivative $\boldsymbol{A'(q)}$

1 pt for $\boldsymbol{A'(q) = 0}$

1 pt for correct values of x and y.

10. Suppose that we wish to calculate the area under the curve $h(x) = \ln x$ over the interval [2, 6].

a. (3 points) Approximate this area using a left-endpoint sum (i.e. Riemann left sum) with $n = 4$. Express your answer to the nearest tenth. Show your work. *(*An answer produced using only a calculator will earn no credit.)

SOLUTION: 4.8 (2 pts)
1 pt for using only the left hand values of h(x) and $\Delta x = 1$

b. (2 points) Is your answer from part (a) an overestimate or an underestimate of the true value of the area? Explain your answer in a complete sentence.

SOLUTION: Underestimate (1 pt)
1 pt for correct justification
Example justification: "For an increasing function like h(x), each left hand value will be the lowest value for each rectangle's interval."

c. (3 points) Given that $H(x) = x \ln x - x$ is an antiderivative of $h(x) = \ln x$, use the Fundamental Theorem of Calculus to find the <u>exact area</u> beneath the curve $h(x) = \ln x$ over the interval [2, 6].

SOLUTION: Area = $6\ln(6) - 2\ln(2) - 4$
1 pt for any evidence of the FToC
1 pt for correct use of the FToC
1 pt for exact valued answer

11. (5 points) Given the function *q(x)* below, use calculus to find a *q'(0)*. Simplify your answer fully. You must show all work for full credit.

$$q(x) = \frac{2\sin(x)}{x^2 + 3}$$

SOLUTION: $q'(0) = \frac{2}{3}$
1 pt for some evidence of the quotient rule
1 pt for both correct derivatives (f' and g')
2 pts for correct q'(x)
1 pt for correct value for q'(0)

12. (4 points) Let $A(x) = x^x$

Use the limit definition of the derivative to write an explicit expression for $A'(4)$. Your answer should not involve the letter *A*. Do not attempt to evaluate or simplify the limit. Please write your final answer in the answer box provided below.

1 pt for some difference quotient with a limit as h→ $\mathbf{0}$
1 pt for correct substitution of 4 + h
2 pts for correct limit and dq for A'(4) below

SOLUTION: $\boldsymbol{A'(4) = \lim_{h\to 0}\left(\frac{(4+h)^{4+h}-256}{h}\right)}$

13. (5 points) The number of people being vaccinated in a small city is steadily increasing. Let $P(t) = 5t \arctan(t)$ represent the total number vaccinated (in thousands of people) over *t* weeks. What is the rate of change of vaccinated people at the 8-week mark? You must use calculus and show all work. Include units and round your final answer to 2 decimal places.

SOLUTION: $\boldsymbol{P'(t) = 7.85\ thousands\ of\ people\ per\ week}$
1 pt for evidence of the product rule
2 pts for correct expression for P'(t)
1 pt for P'(8) = 7.85
1 pt for correct units

14.

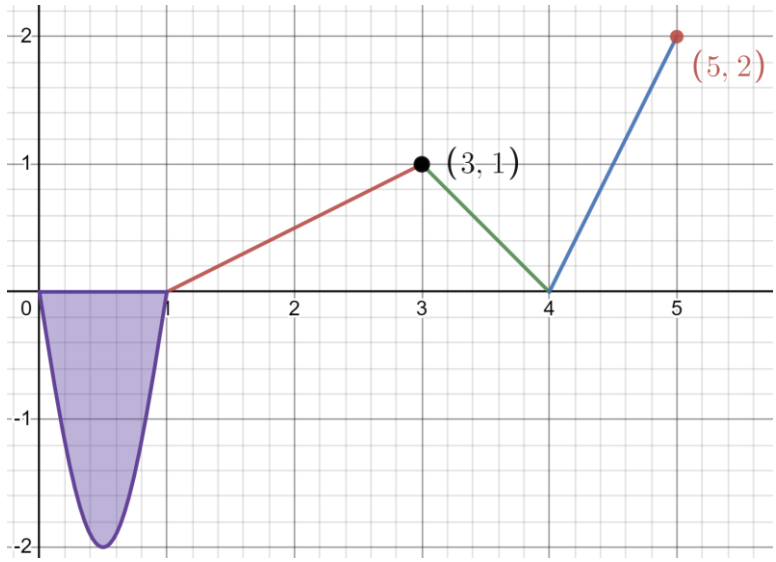

Below is the graph of a function $y = f(x)$.

Assume that the area of the shaded region is 1.6.

a. (4 points) Find $\int_0^5 f(x)dx$. Show your work.

SOLUTION: 0.9

1 pt for using -1.6 not +1.6

1 pt for evidence of area calculations

2 pts for correct answer

b. (4 points) Find $\int_1^3 (3 - 2f(x))dx$. Show your work.

SOLUTION: 4

1 pt for splitting the integral correctly

1 pt for finding $\int_1^3 3\, dx = 6$

1 pt for finding area of triangle on [1 , 3]

1 pt for correct answer

Elementary Tools from Algebra and Geometry

Quadratic Formula: $ax^2 + bx + c = 0 \quad \Longrightarrow \quad x = \dfrac{-b \pm \sqrt{b^2 - 4ac}}{2a}$

Rectangle Area = base $\times$ height

Surface area of a 3D shape = sum of all side areas

Volume of a rectangular box = length $\times$ width $\times$ height.

Five derivative rules for operations on functions.

Constant Multiples: $\dfrac{d}{dx}\Big(cf(x)\Big) = cf'(x)$

Sums & Differences: $\dfrac{d}{dx}\Big(f(x) \pm g(x)\Big) = f'(x) \pm g'(x)$

Product Rule: $\dfrac{d}{dx}\Big(f(x) \cdot g(x)\Big) = f'(x)g(x) + f(x)g'(x)$

Quotient Rule: $\dfrac{d}{dx}\Big(\dfrac{f(x)}{g(x)}\Big) = \dfrac{f'(x)g(x) - f(x)g'(x)}{(g(x))^2}$

Chain Rule: $\dfrac{d}{dx}\Big(f(g(x))\Big) = f'(g(x)) \cdot g'(x)$

Ten derivative rules for functions

Derivative of a Constant: $\dfrac{d}{dx}(c) = 0$

The Power Rule: $\dfrac{d}{dx}\Big(x^n\Big) = nx^{n-1}$

Exponential Functions: General Case: $\dfrac{d}{dx}\Big(a^x\Big) = a^x \cdot \ln(a)$ Special Case: $\dfrac{d}{dx}\Big(e^x\Big) = e^x$

Three Trigonometric Rules:

$\dfrac{d}{dx}\Big(\sin(x)\Big) = \cos(x)$

$\dfrac{d}{dx}\Big(\cos(x)\Big) = -\sin(x)$

$\dfrac{d}{dx}\Big(\tan(x)\Big) = \sec^2(x) = \dfrac{1}{\cos^2(x)}$

Three Inverse Function Rules:

$\dfrac{d}{dx}\Big(\ln(x)\Big) = \dfrac{1}{x}$

$\dfrac{d}{dx}\Big(\arctan(x)\Big) = \dfrac{1}{1+x^2}$

$\dfrac{d}{dx}\Big(\arcsin(x)\Big) = \dfrac{1}{\sqrt{1-x^2}}$

General Antiderivative Rules

If k is a constant $\displaystyle\int k\,dx = kx + C$

$\displaystyle\int x^n\,dx = \frac{x^{n+1}}{n+1} + C$, when $n \neq -1$

$\displaystyle\int a^x\,dx = \frac{a^x}{\ln(a)} + C$

$\displaystyle\int e^x\,dx = e^x + C$

$\displaystyle\int \cos(x)\,dx = \sin(x) + C$

$\displaystyle\int \sin(x)\,dx = -\cos(x) + C$

$\displaystyle\int \sec^2(x)\,dx = \tan(x) + C$

$\displaystyle\int \frac{1}{x}\,dx = \ln(|x|) + C$

$\displaystyle\int \frac{1}{1+x^2}\,dx = \arctan(x) + C$

$\displaystyle\int \frac{1}{\sqrt{1-x^2}}\,dx = \arcsin(x) + C$